Crack the Code

Angle Rules

Find the value of x in each of the diagrams below.

A	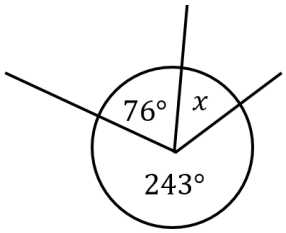	**B**	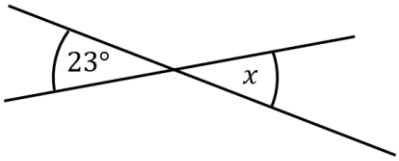
C	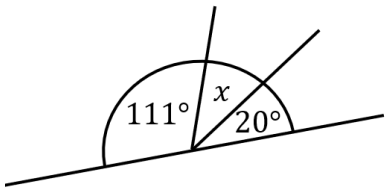	**D**	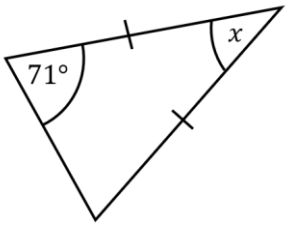
E	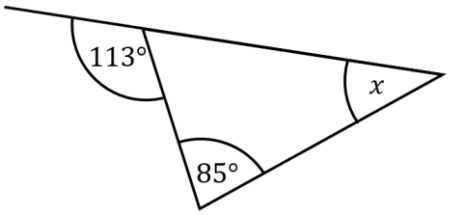	**F**	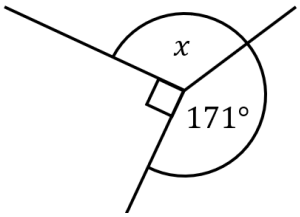
G	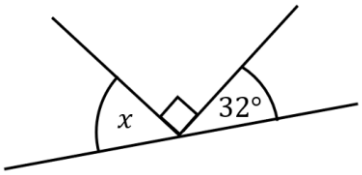	**H**	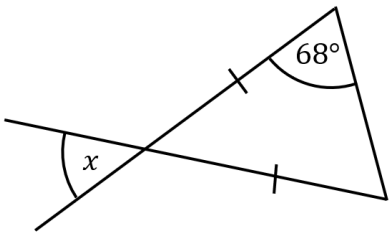
I	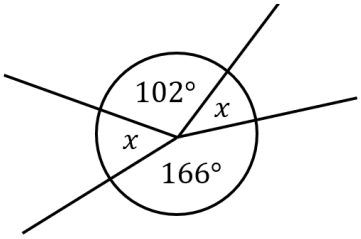	**J**	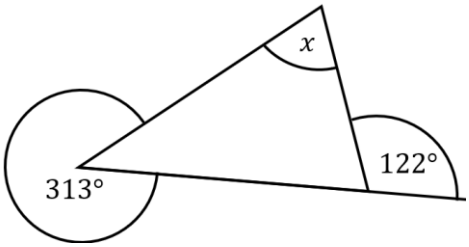
K	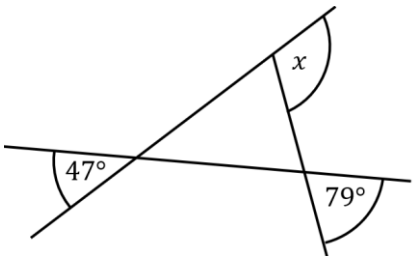	**L**	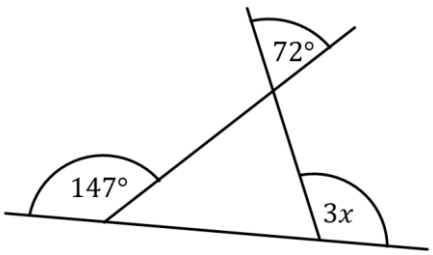

To get the three-digit code, add all your answers together.