Sort It Out	Area and Perimeter

Sort these shapes into the four categories given. Where possible, state the area and perimeter of each shape.

1	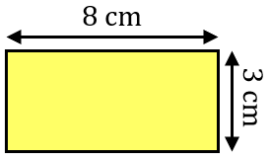	**2**	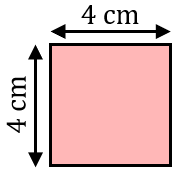	**3**	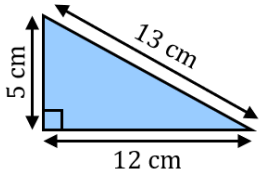
4	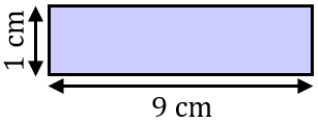	**5**	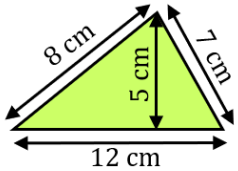	**6**	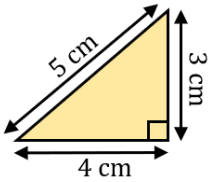
7	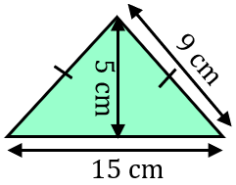	**8**	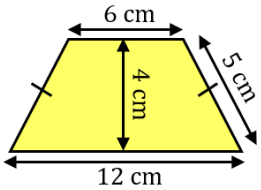	**9**	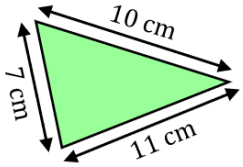
10	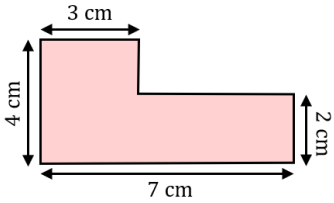	**11**	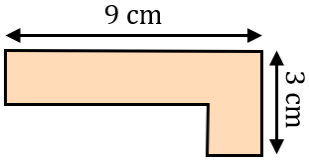	**12**	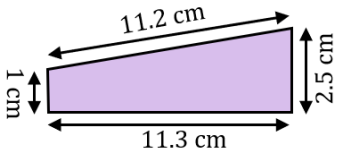

A	The area (in cm^2) of the shape is greater than its perimeter (in cm)	**B**	The area (in cm^2) of the shape is less than its perimeter (in cm)
C	The area (in cm^2) and perimeter (in cm) of the shape are the same	**D**	There is not enough information to calculate both area and perimeter